Module 06: A European Crisis? Demographics and Immigration

Evidence 16: Population Pyramid for France, 1950, 2000, and 2050

Questions to Consider

- What can you conclude from the graph below?
- How much will the average age of the population increase?
- What differences can you see in gender balance?
- What might the consequences of such changes be?

Data

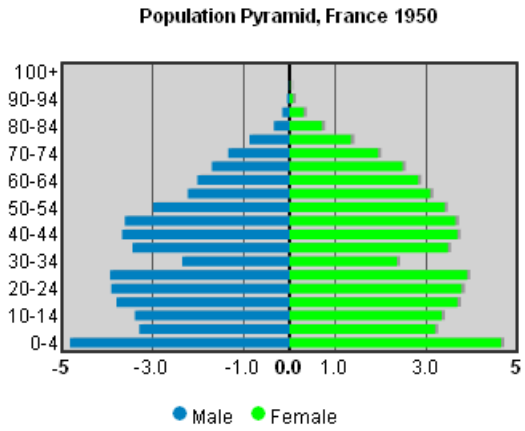

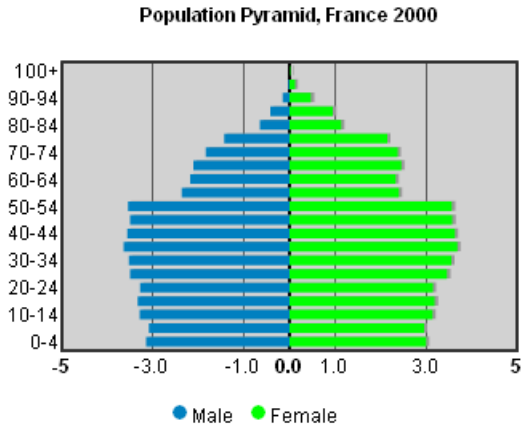

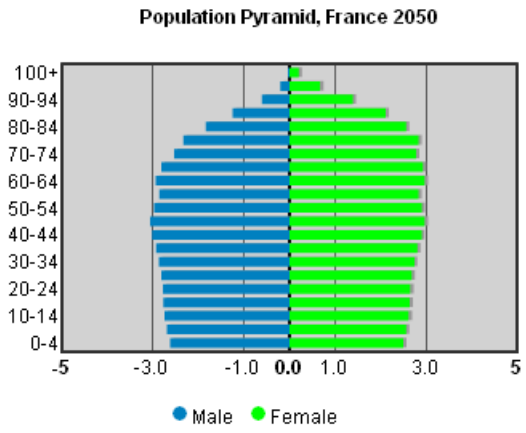
Population Pyramid, France 2050
100+
90-94
80-84
70-74
60-64
50-54
40-44
30-34
20-24
10-14
0-4
-5
-3.0
-1.0
0.0
1.0
3.0
5
Male
Female